**Nuclear Transformations**

Fusion:

$$13H + 12H \rightarrow 24He + 01n + Energy$$

$$12H + 12H \rightarrow 13H + p^{+} + Energy$$

$$23He + 23He \rightarrow 24He + 2p^{+} + Energy$$

Fission:

$$01n + 92235U \rightarrow 56141Ba + 3692Kr + 301n + Energy$$

$$01n + 511B \rightarrow 37Li^{3+} + 24He^{2+} + Energy$$

Determine the missing part of the nuclear transformations below and classify it as a fission or fusion reaction:

$$01n + 92235U \rightarrow 3790Rb + 201n + ?$$

$$01n + 92235U \rightarrow 3890Sr + 401n + ?$$

$$714N + 24He \rightarrow 11H + ?$$

$$88226Ra \rightarrow 86222Rn + ?$$

$$92233U \rightarrow 90229Th + ?$$

$$101257Md \rightarrow 224 \propto + ?$$

$$99253Es + 24He \rightarrow 01n + ?$$

$$36Li + 12H \rightarrow 2\,?$$

$$23He + ? \rightarrow 47Be + \gamma$$

Answers:

$01n + 92235U \rightarrow 3790Rb + 2\,01n + 55144Cs$ - fission

$01n + 92235U \rightarrow 3890Sr + 4\,01n + 54142Xe$ - fission

$714N + 24He \rightarrow 11H + 817O$ - fusion

$88226Ra \rightarrow 86222Rn + 24He$ - fission

$92233U \rightarrow 90229Th + 24He$ - fission

$101257Md \rightarrow 224\ \propto + 97249Bk$ - fission

$99253Es + 24He \rightarrow 01n + 101256Md$ - fusion

$36Li + 12H \rightarrow 2\,24He$ - fusion

$23He + 24He \rightarrow 47Be + \gamma$ - fusion